ATIVIDADE EAD - EDUCAÇÃO INFANTIL

ALUNO (A):_____

SÉRIE: PRÉ I **DATA:** ____/____/_____

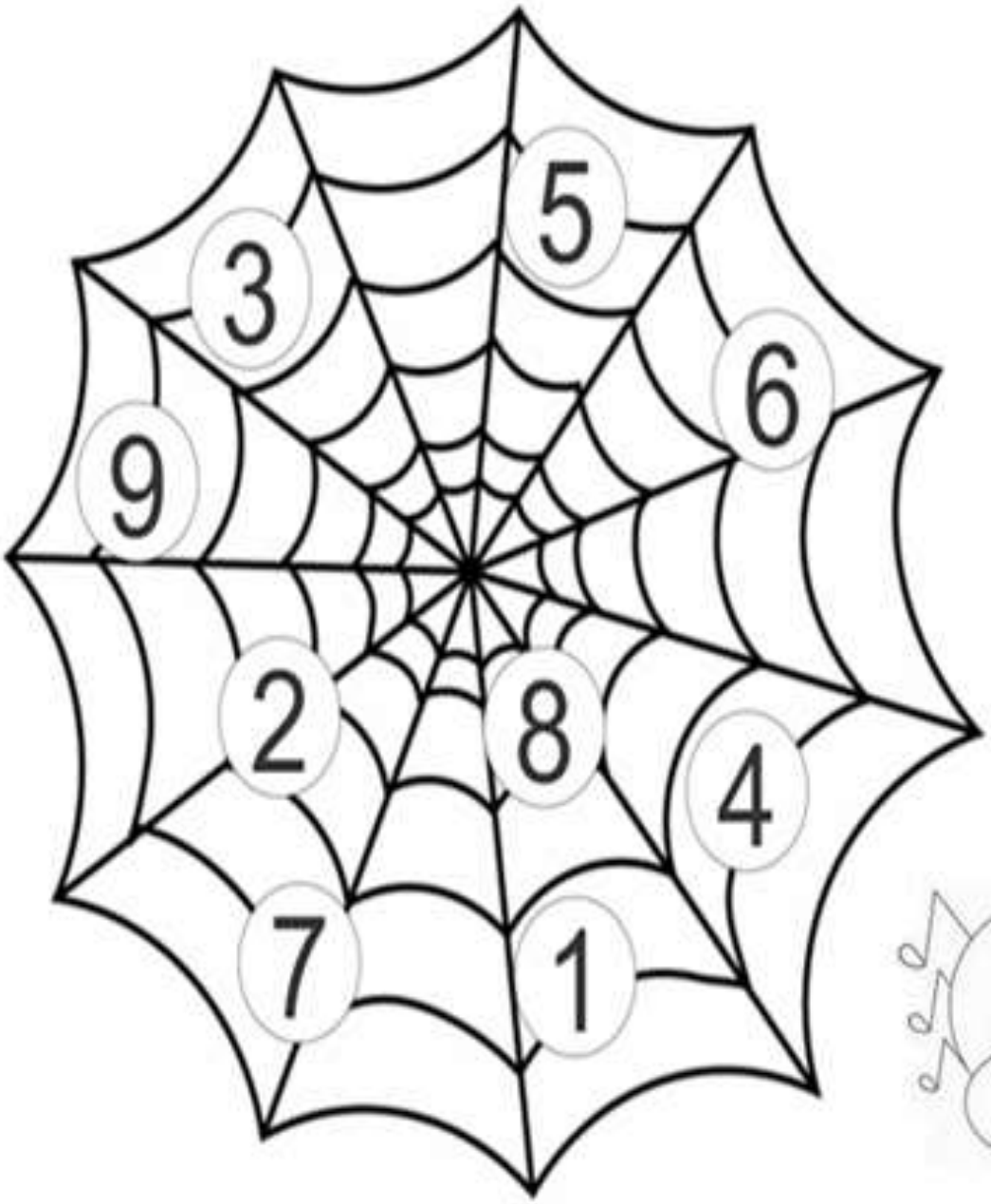

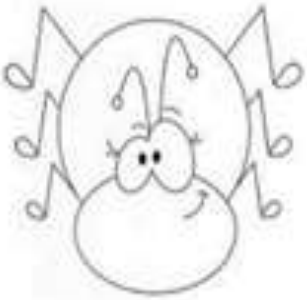

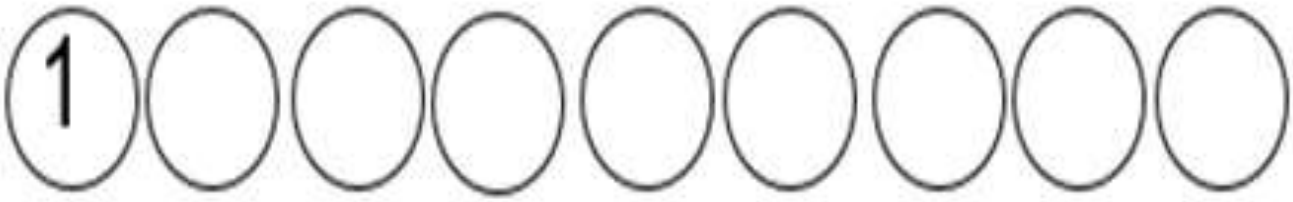

COM A AJUDA DE SEUS PAIS, AJUDE DONA ARANHA A ORGANIZAR OS NÚMEROS QUE CAIRAM EM SUA TEIA NA SEQUÊNCIA CORRETA.

ATIVIDADE EAD - EDUCAÇÃO INFANTIL

ALUNO (A):_____

SÉRIE: PRÉ I **DATA:** ____/____/_____

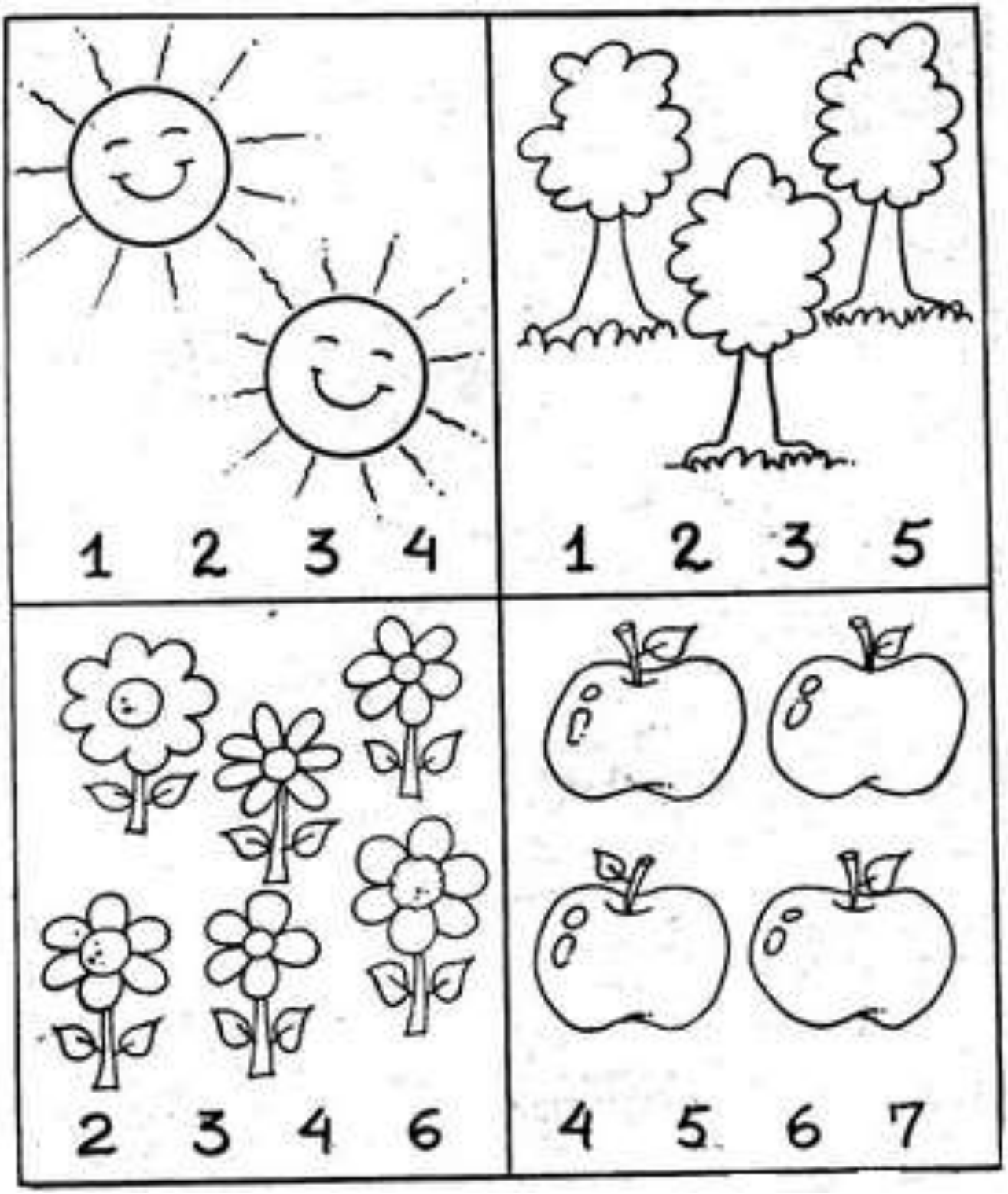

OBSERVE AS ILUSTRAÇÕES, IDENTIFIQUE E CIRCULE O NUMERAL QUE REPRESENTA A QUANTIDADE DE FIGURAS ABAIXO.

ATIVIDADE EAD - EDUCAÇÃO INFANTIL

ALUNO (A):_____

SÉRIE: PRÉ I **DATA:** ____/____/_____

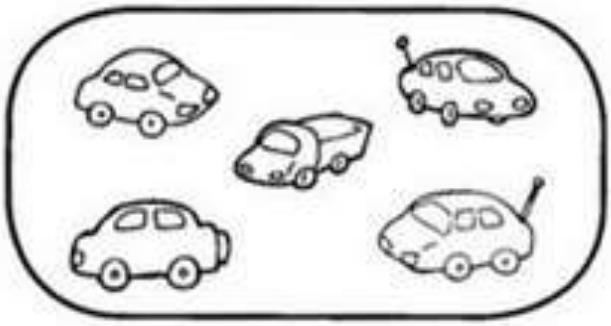

PINTE O CIRCULO REFERENTE AO NUMERAL QUE CORRESPONDE À QUANTIDADE DE FIGURAS.

2 4

1 5

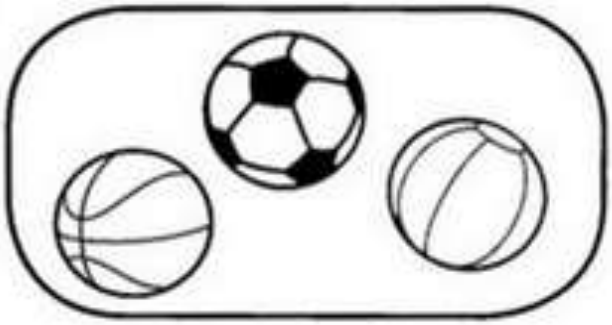

5 3

2 4

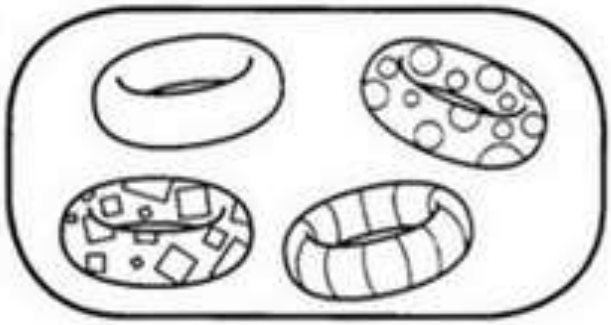

1 5

4 3

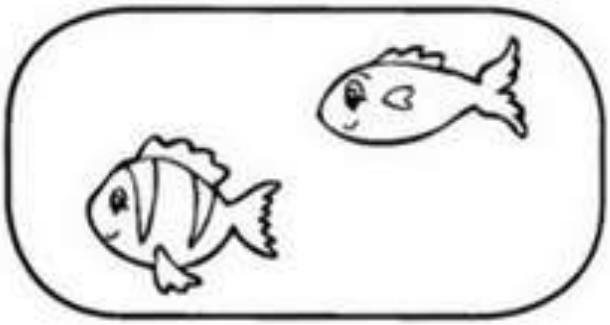

3 5

1 2

ATIVIDADE EAD - EDUCAÇÃO INFANTIL

ALUNO (A):_____

SÉRIE: PRÉ I **DATA:** ____/____/_____

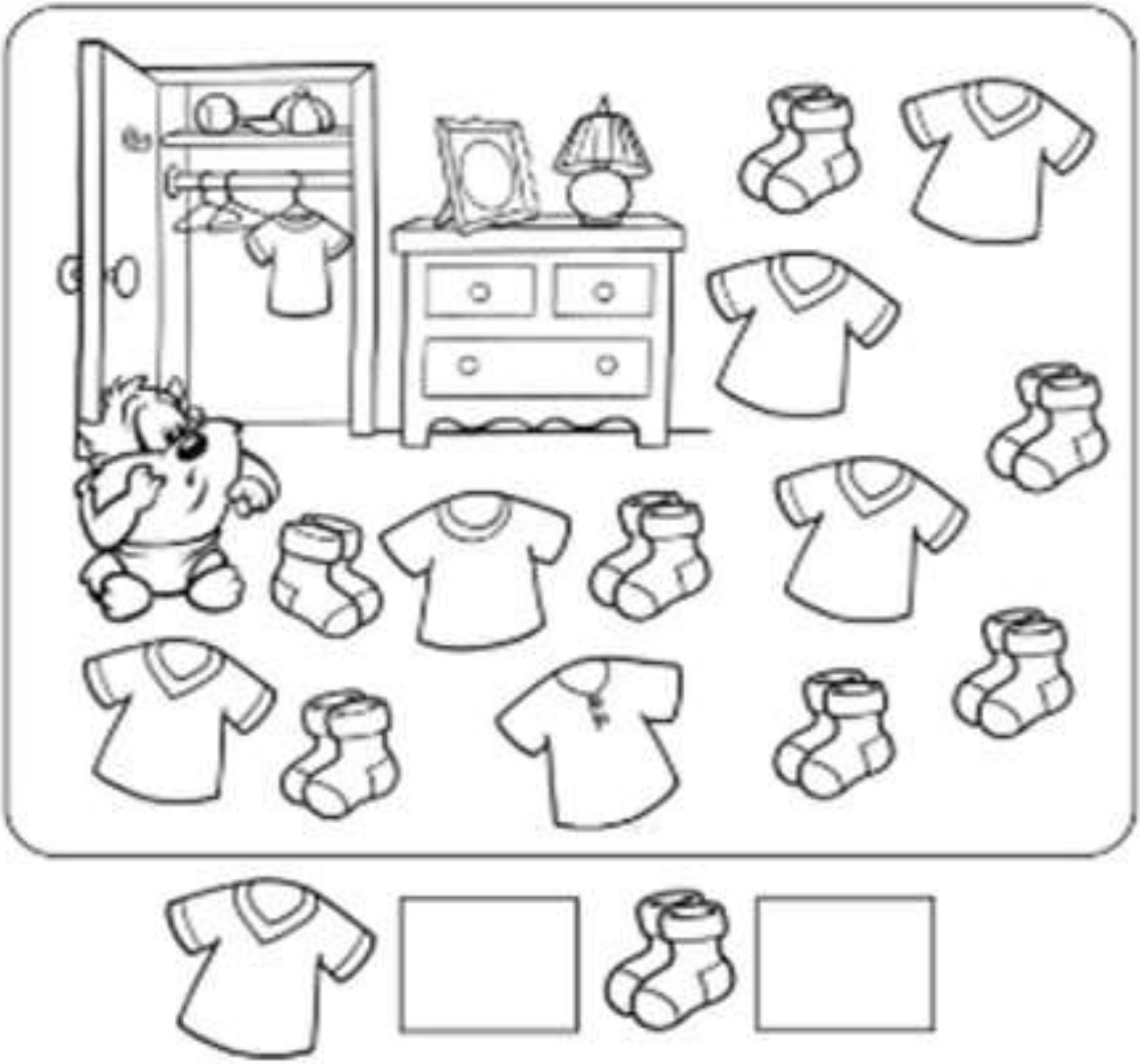

AJUDE O TAZ A CONTAR A QUANTIDADE DE BLUSAS E MEIAS QUE ELE TEM. REGISTRE O NÚMERO QUE REPRESENTADA QUANTIDADE DE CADA PEÇA.

AGORA COMPLETE A SEQUÊNCIA NÚMERICA DE 1 A 10.

1									10

ATIVIDADE EAD - EDUCAÇÃO INFANTIL

ALUNO (A):_____

SÉRIE: PRÉ I **DATA:** ____/____/_____

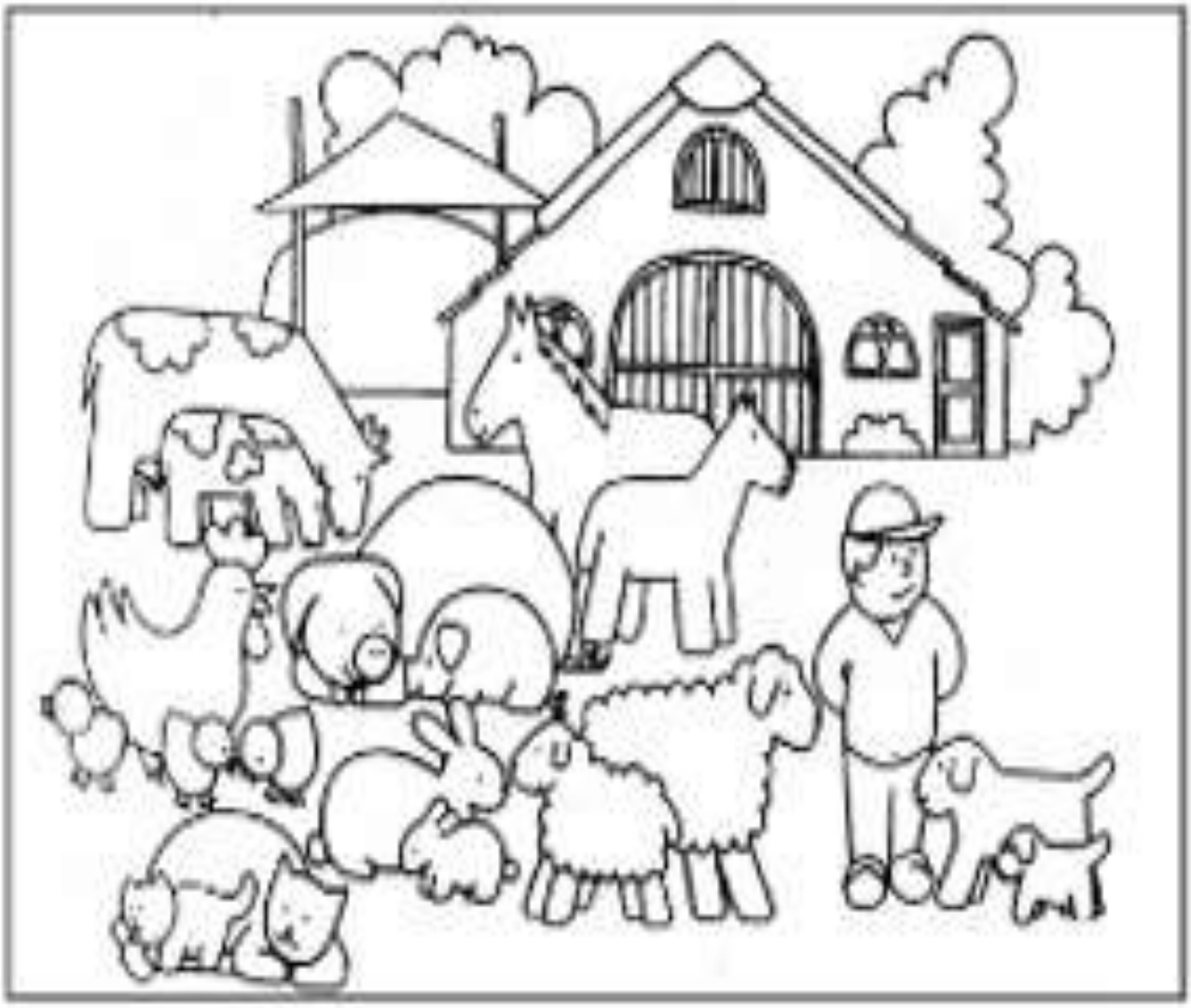

COM ATENÇÃO OBSERVE O SÍTIO DO SEU LOBATO, CONTE OS ANIMAIS QUE APARECEM E REGISTRE O NUMERAL QUE REPRESENTA ESSA QUANTIDADE.

NÚMERO DE ANIMAIS:

AGORA COMPLETE A SEQUÊNCIA NÚMERICA DE 1 A 10.

1									10

ATIVIDADE EAD - EDUCAÇÃO INFANTIL

ALUNO (A):_____

SÉRIE: PRÉ I **DATA:** ____/____/_____

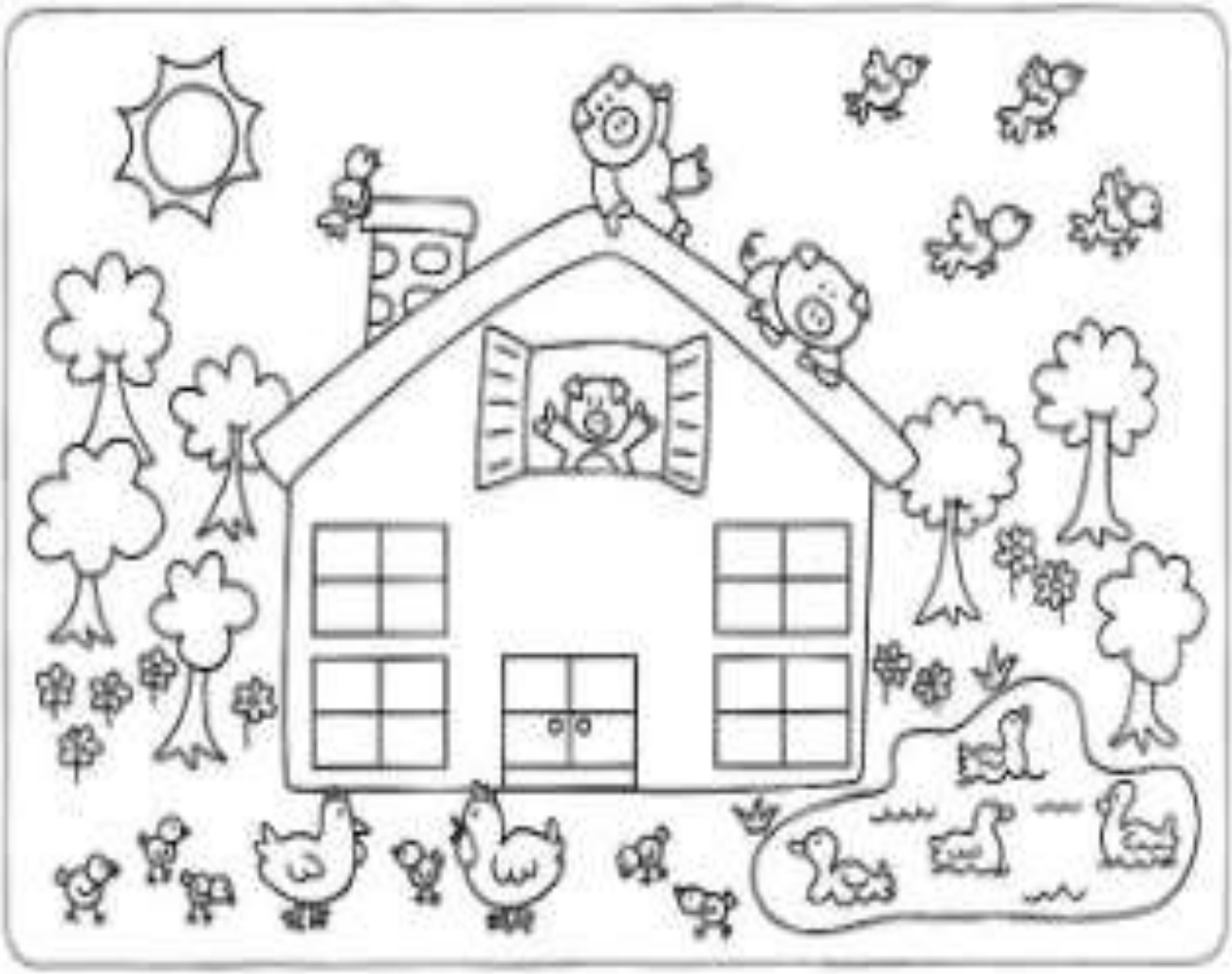

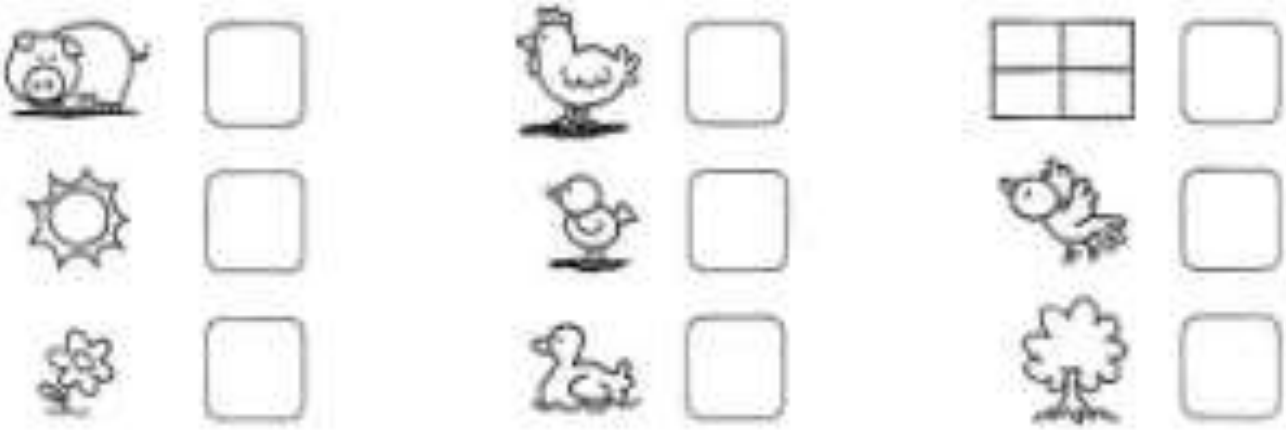

COM ATENÇÃO OBSERVE A CASA DOS PORQUINHOS, CONTE OS ELEMENTOS QUE APARECEM E REGISTRE O NUMERAL QUE REPRESENTA A QUANTIDADE DE CADA UM.

ATIVIDADE EAD - EDUCAÇÃO INFANTIL

ALUNO (A):_____

SÉRIE: PRÉ I **DATA:** ____/____/_____

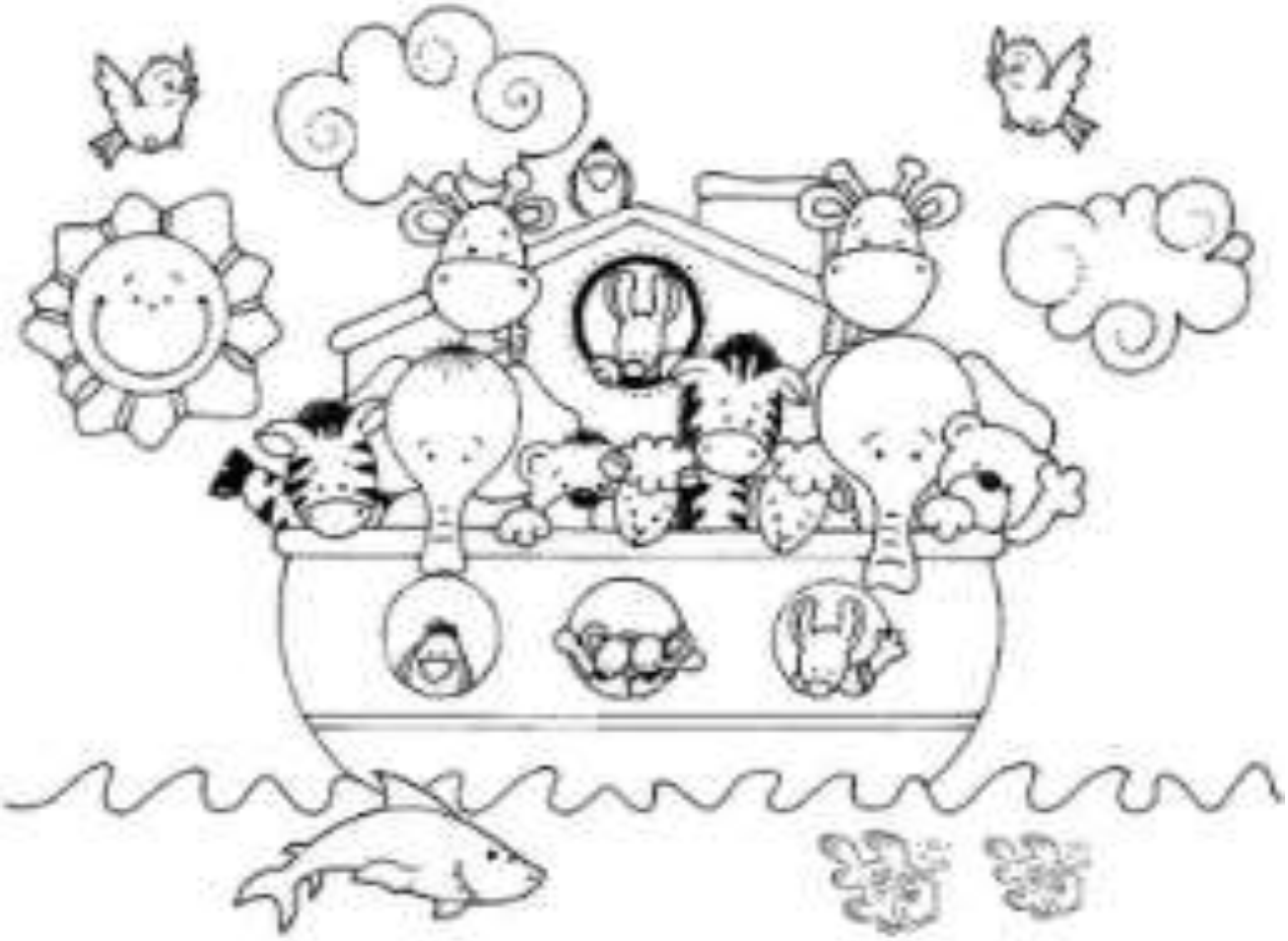

OBSERVE A ARCA DE NOE E RESOLVA OS PROBLEMAS MATEMÁTICOS.

- QUANTOS ANIMAIS VOCÊ PODE VER DENTRO DA ARCA? ☐

- QUANTOS ESTÃO FORA DA ARCA? ☐

- SE CONTARMOS TODOS OS ANIMAIS QUE APARECEM NA IMAGEM, QUANTOS PODEMOS VER NO TOTAL?

☐ + ☐ = ☐ ANIMAIS

ATIVIDADE EAD - EDUCAÇÃO INFANTIL

ALUNO (A):_____

SÉRIE: PRÉ I **DATA:** ____/____/_____

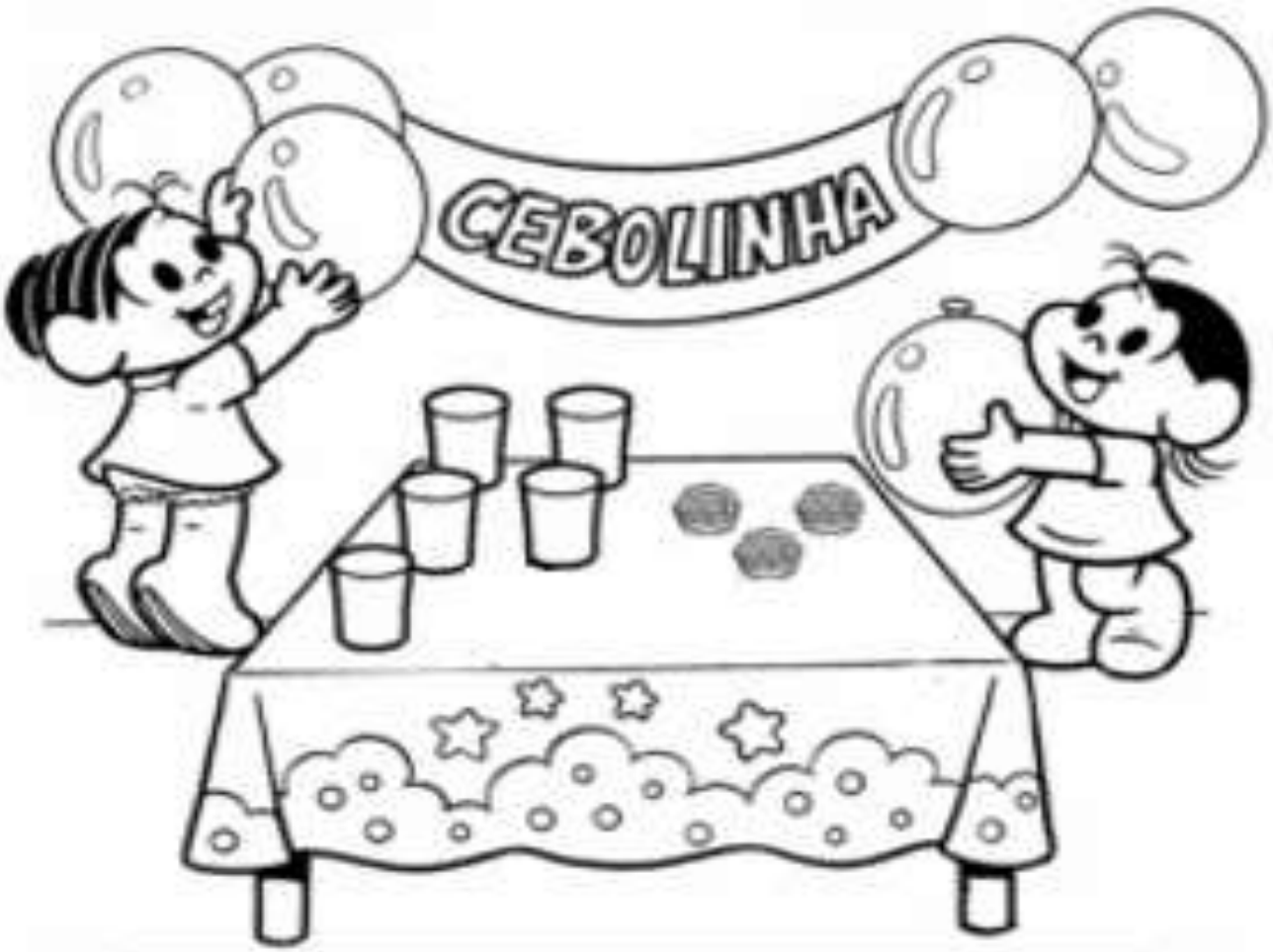

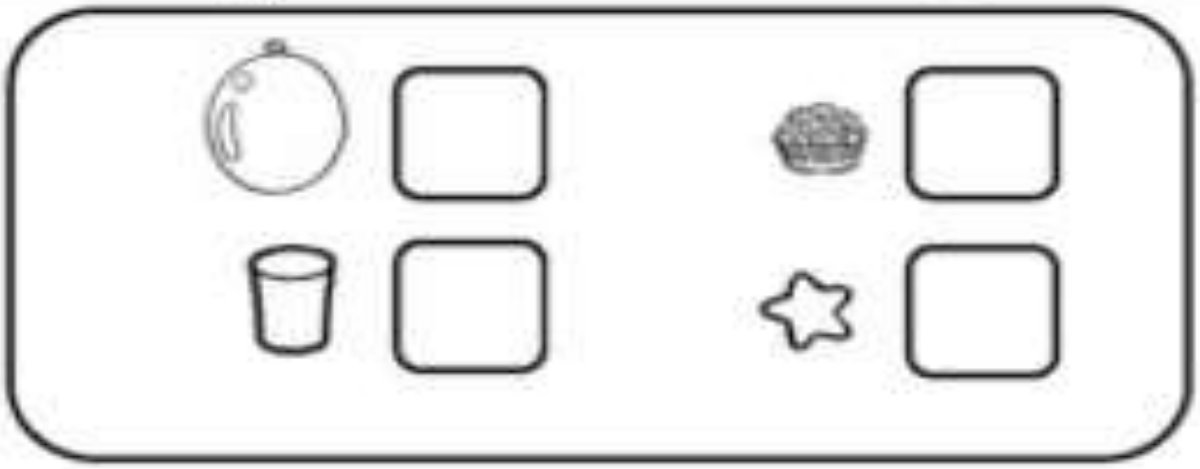

MÔNICA E MAGALI ESTÃO ORGANIZANDO A FESTA DE ANIVERSÁRIO DO CEBOLINHA. CONTE OS ELEMENTOS QUE APARECEM E REGISTRE O NUMERAL QUE REPRESENTA A QUANTIDADE DE CADA UM.

ATIVIDADE EAD - EDUCAÇÃO INFANTIL

ALUNO (A):_____

SÉRIE: PRÉ I **DATA:** ____/____/_____

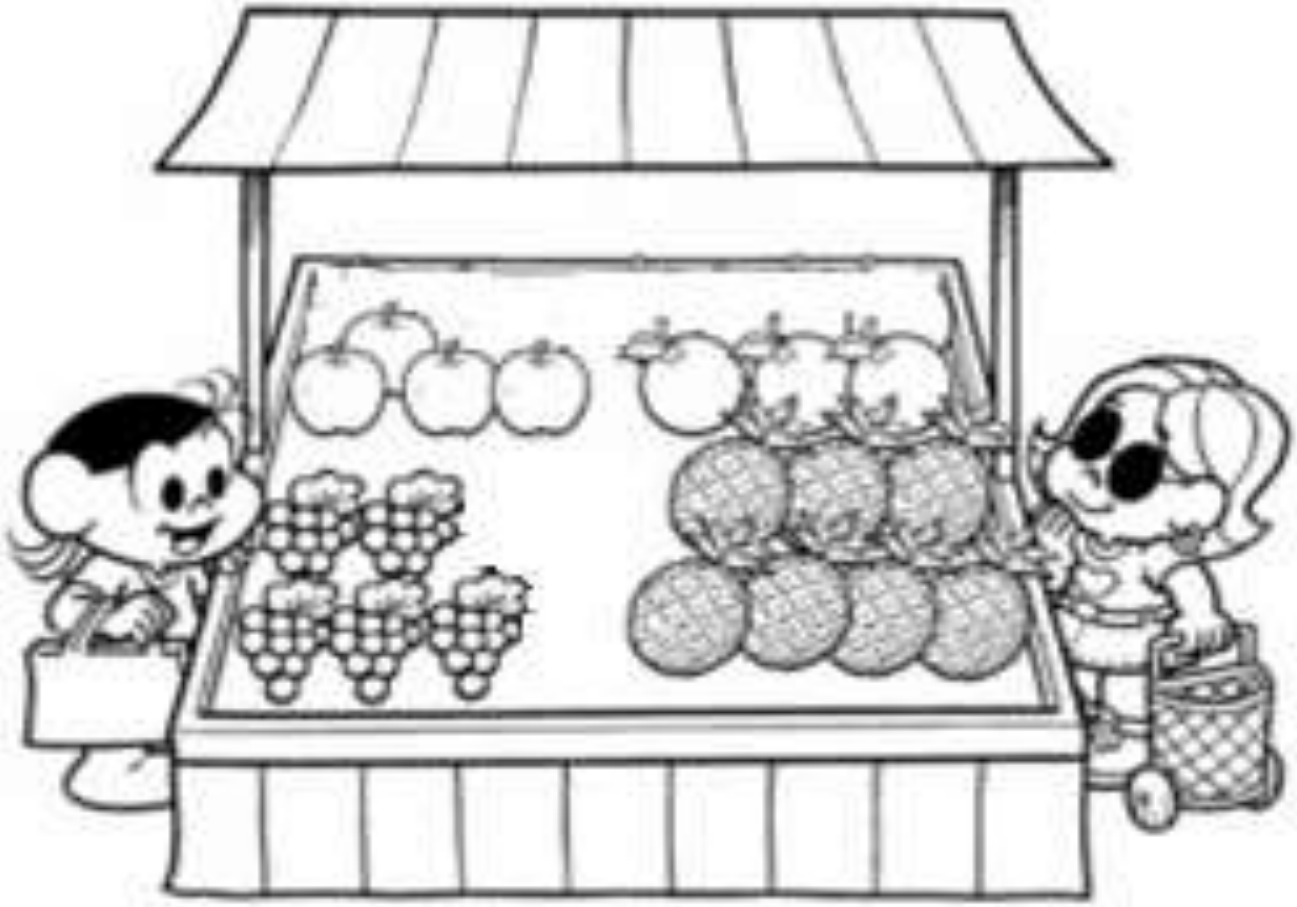

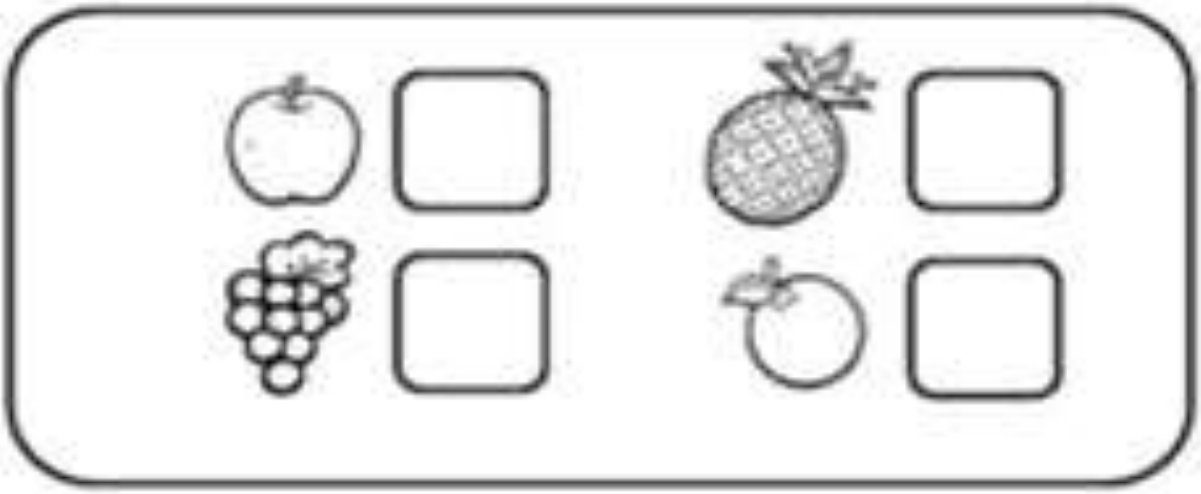

MAGALI E DORINHA FORAM À FEIRA COMPRAR FRUTAS. CONTE E REGISTRE O NUMERAL QUE REPRESENTA A QUANTIDADE DE CADA UMA.